Maths HL7 Core – Area of shapes

1. Find the area of the following shapes

a

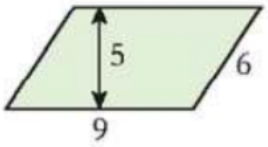

b

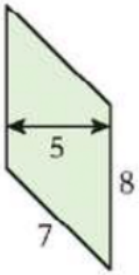

c

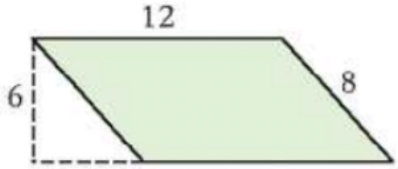

2. Find the area of the following shapes

a

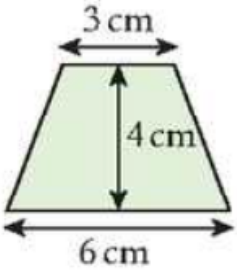

b

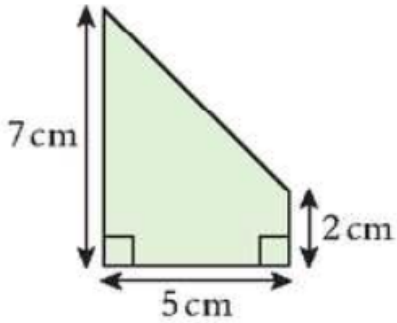

c

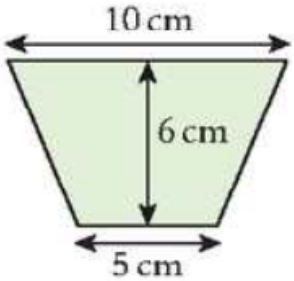

3. Find the area of the following shapes

a

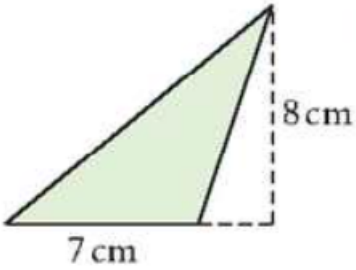

b

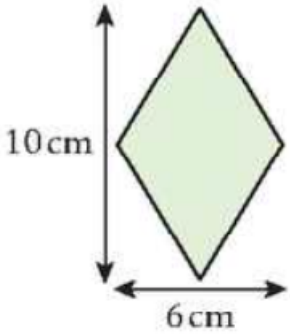

c

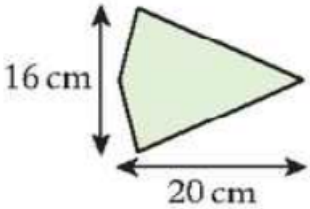

4. Find the area of the following shapes

a

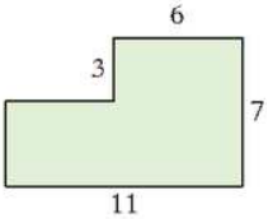

b

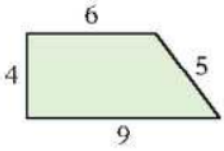

c

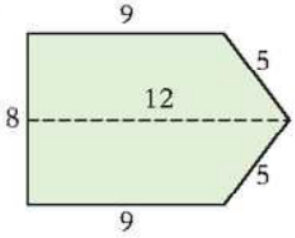

d

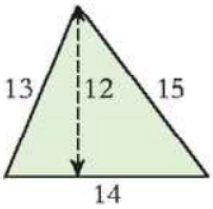

5. Find the **Area AND Circumference** of these circles

a

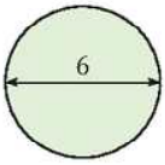

b

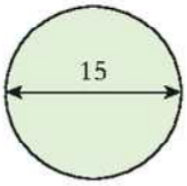

c

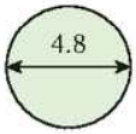

d

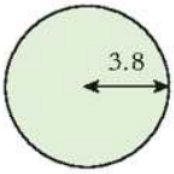

e

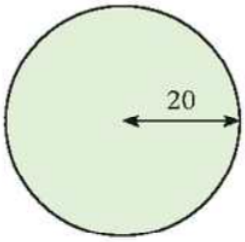

f

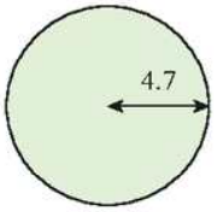