Maths HL11 Area and perimeter of shapes

1.

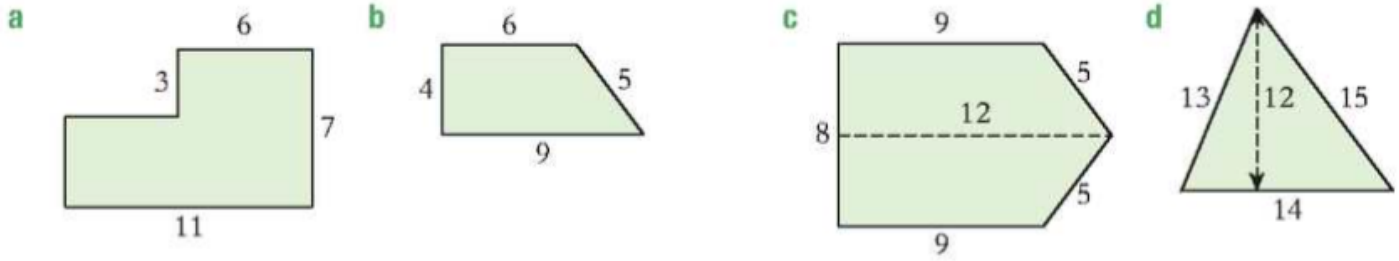

Find the perimeter and area of these shapes. All lengths are in cm.

2.

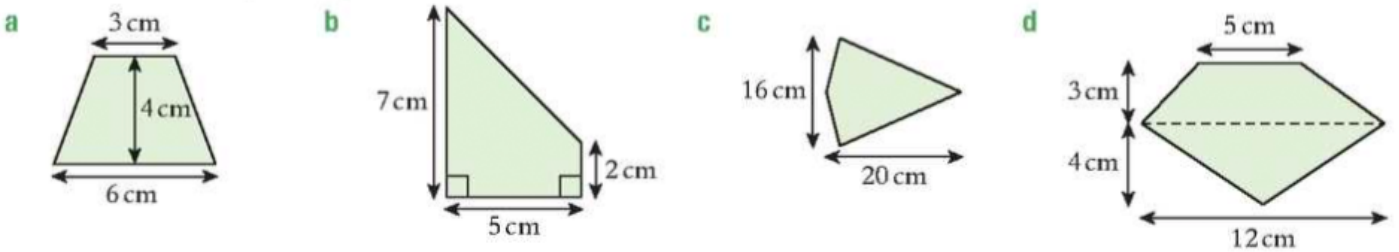

Find the area of these shapes.

3.

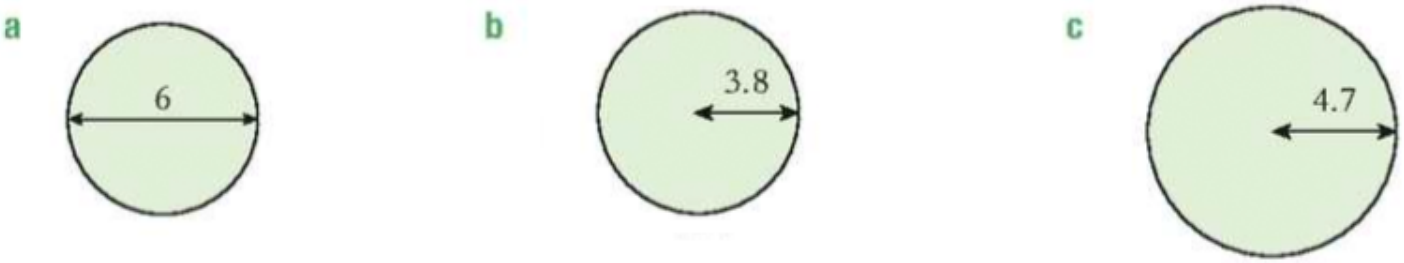

Find the circumference and area of these circles. All lengths are in cm.

4. Calculate the shaded area.

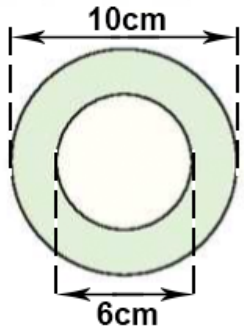

Calculate the shaded area.

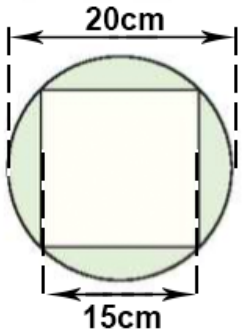

5.

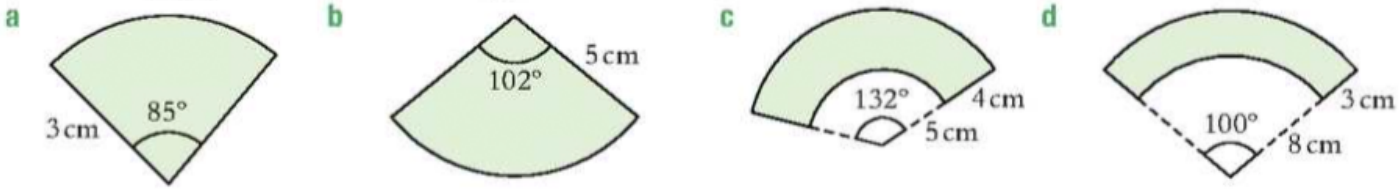

Find the perimeter and area of these shapes.