# Year 10C – HL22 – Similar triangles

The pairs of triangles in this question are similar. Calculate the unknown (lettered) length in each case.

**a**

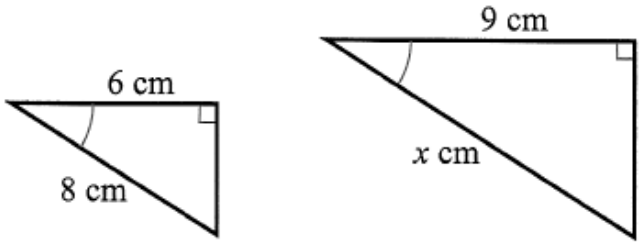


**b**

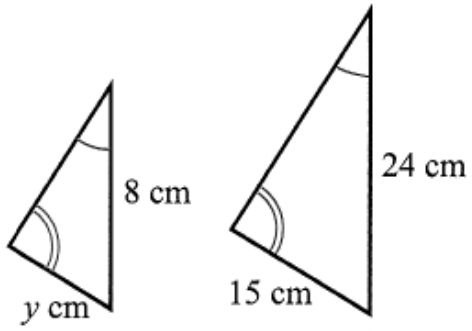


**c**

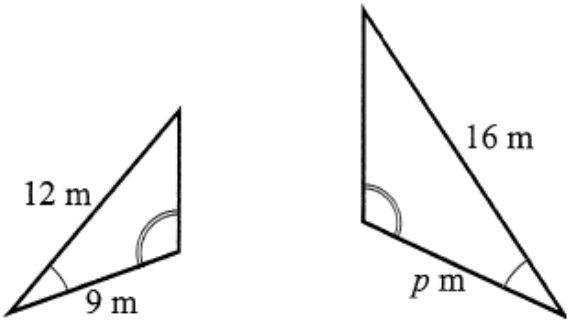


**d**

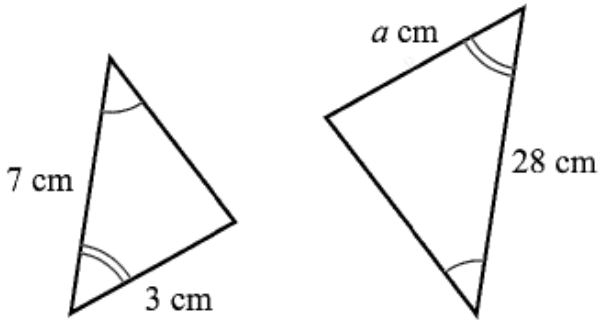


**e**

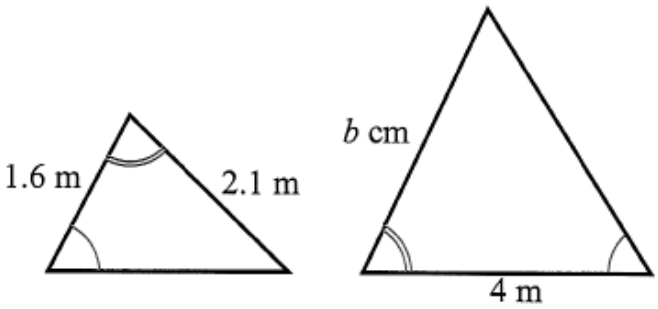


**f**

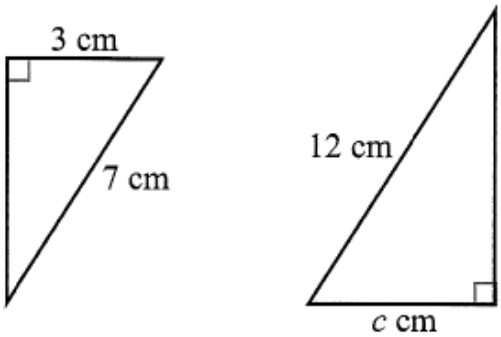